Noms des volumes

a)

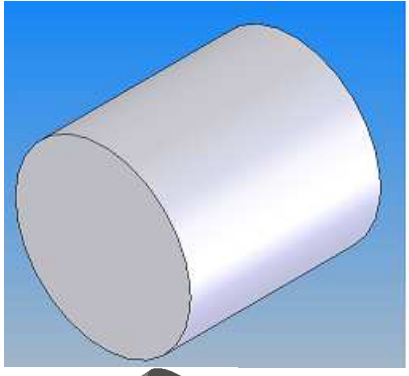

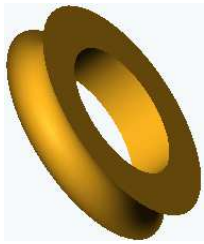

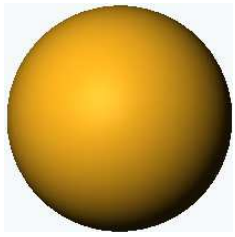

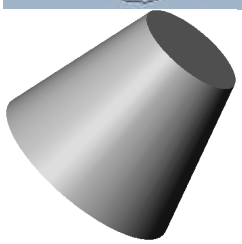

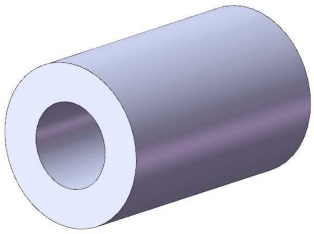

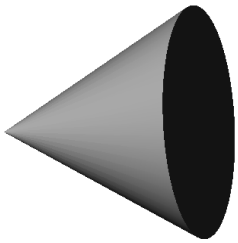

Volume de révolution

b)

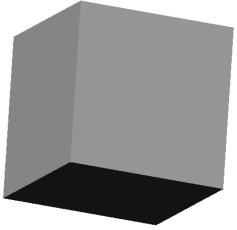

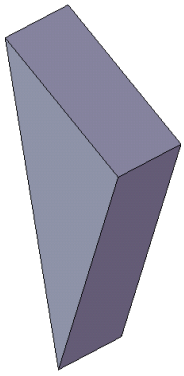

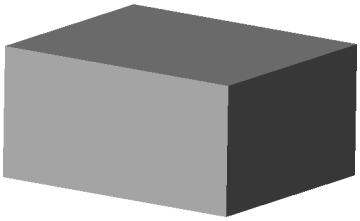

Volume de prismatique

Noms des intersections de volumes

a) _____

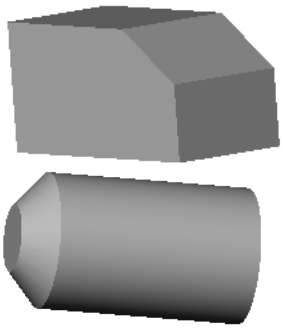

b) _____

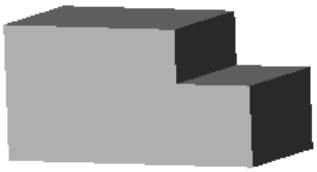

c) _____

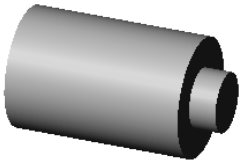

d) _____

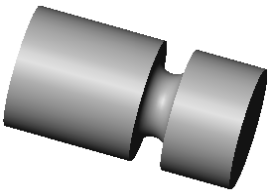

e) _____

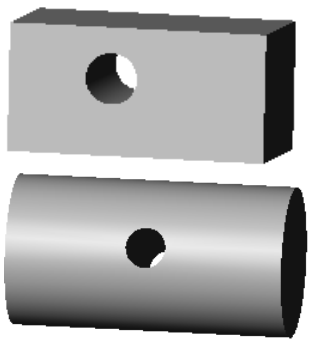

f) _____

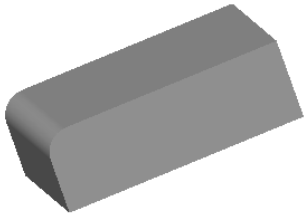

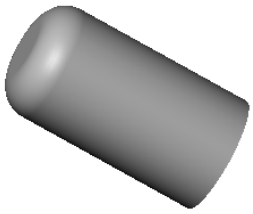

g) _____

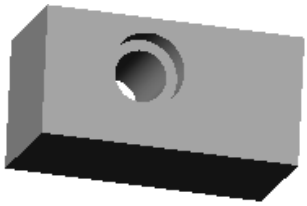

h) _____

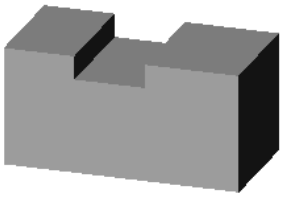

i) _____

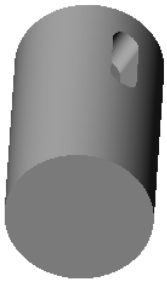

j) _____

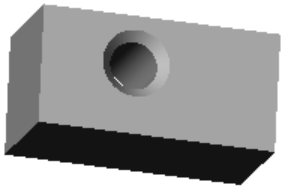

k) _____

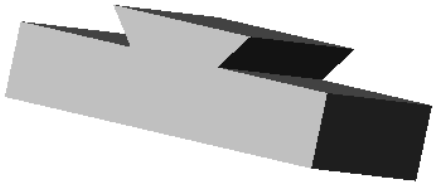

l) _____

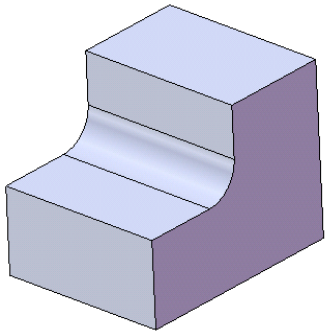

m) _____

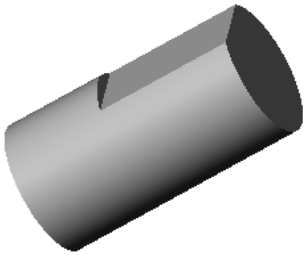

n) _____

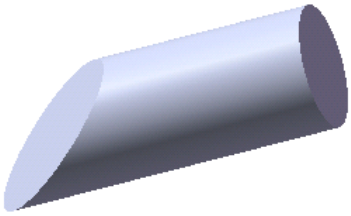

a) Devoirs / 5

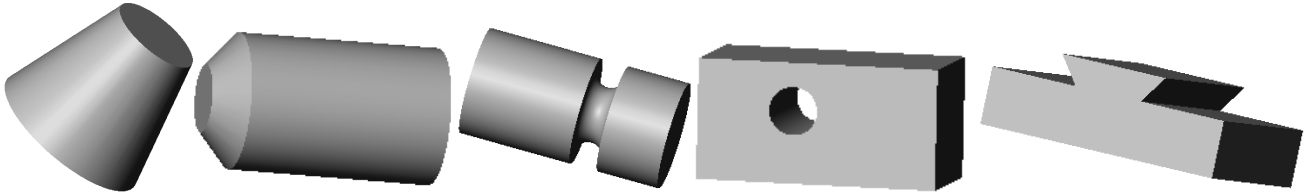

b) Devoirs / 5

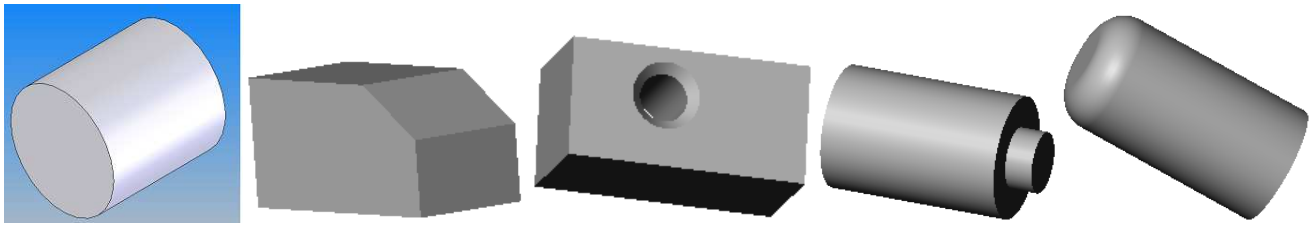

c) Devoirs / 5

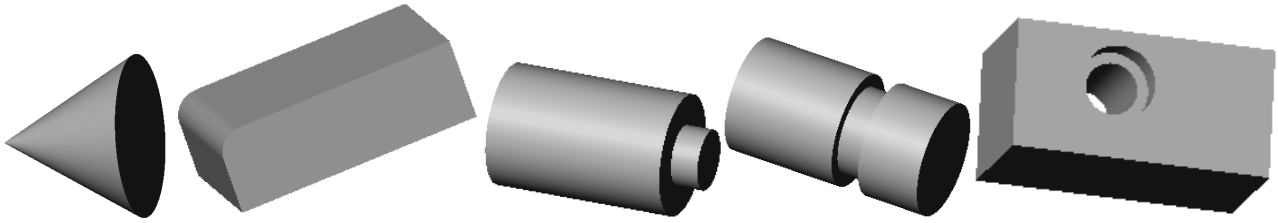

d) Devoirs / 5

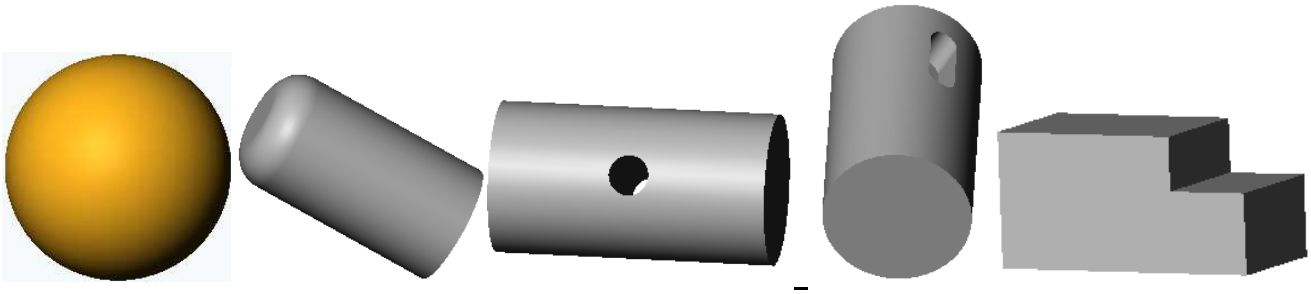

e) Devoirs / 5

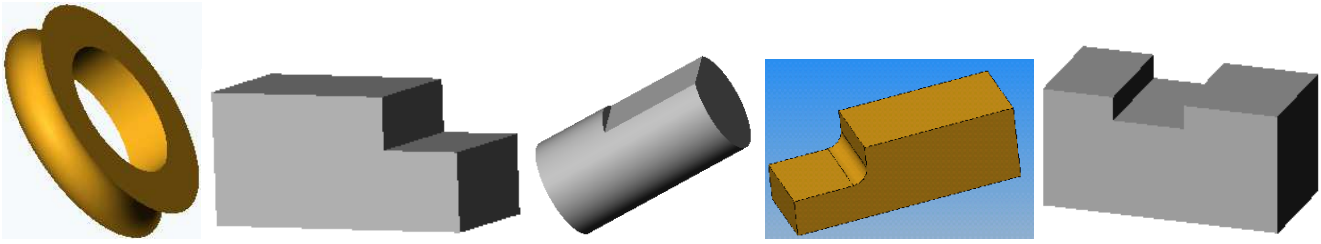